Sheet 53

Name: _____

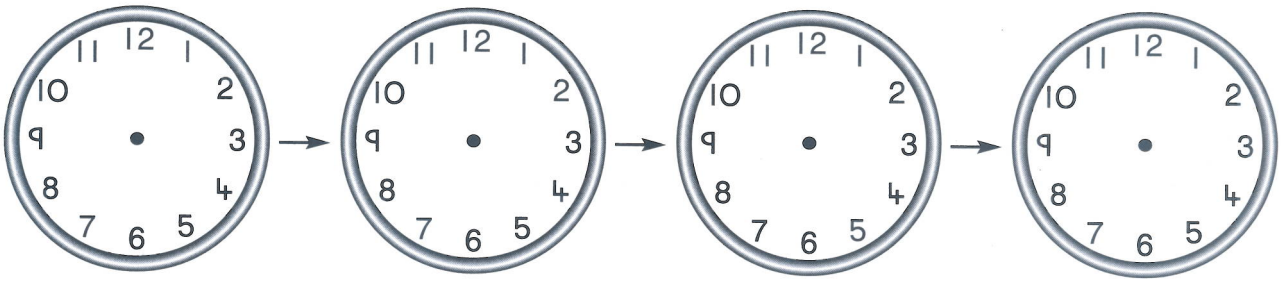

12 o'clock | quarter past 12 | half past 12 | quarter to 1

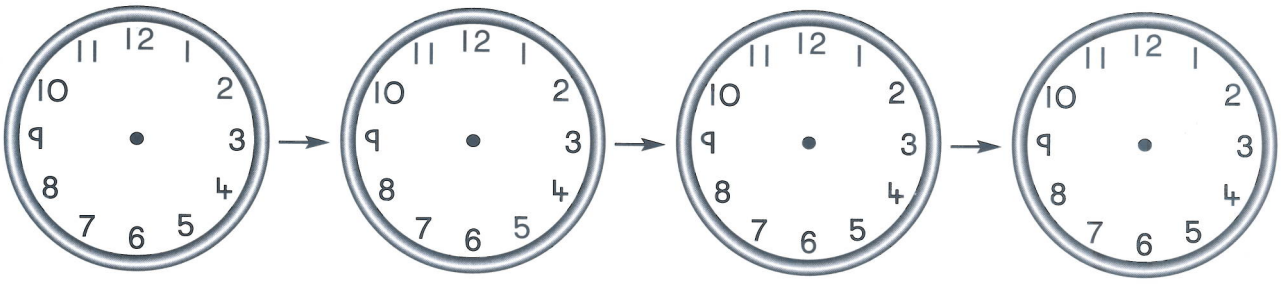

1 o'clock | quarter past 1 | half past 1 | quarter to 2

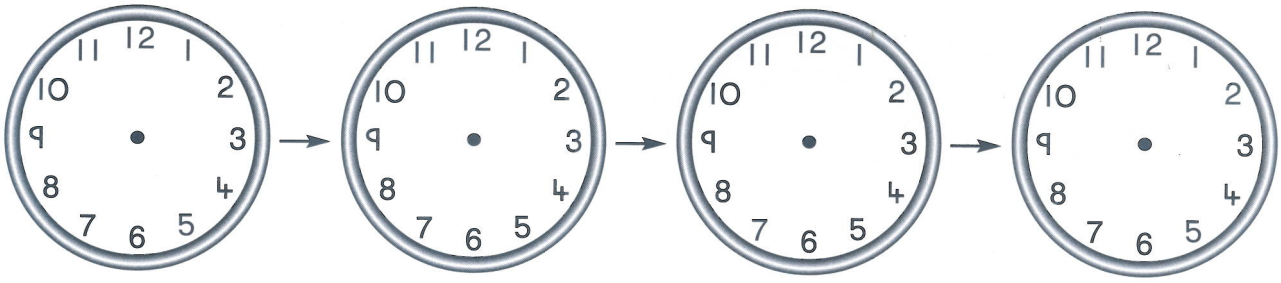

2 o'clock | quarter past 2 | half past 2 | quarter to 3

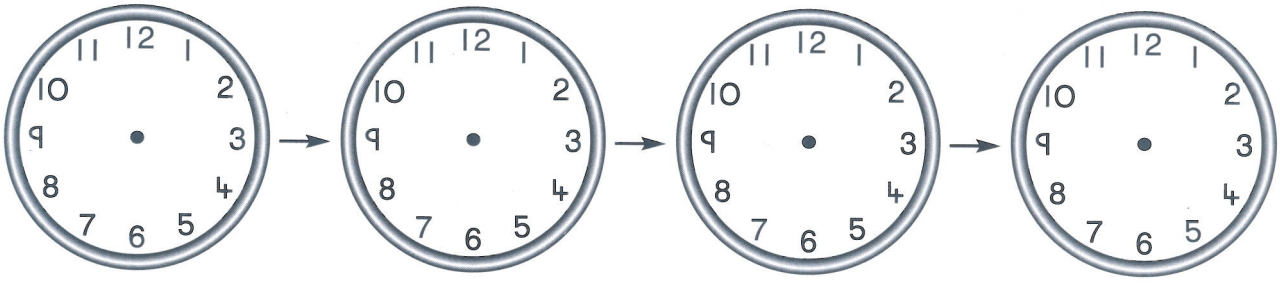

3 o'clock | quarter past 3 | half past 3 | quarter to 4

Classworks Practising Numeracy Through Patterns Year 2 © Len and Anne Frobisher, Nelson Thornes Ltd 2004