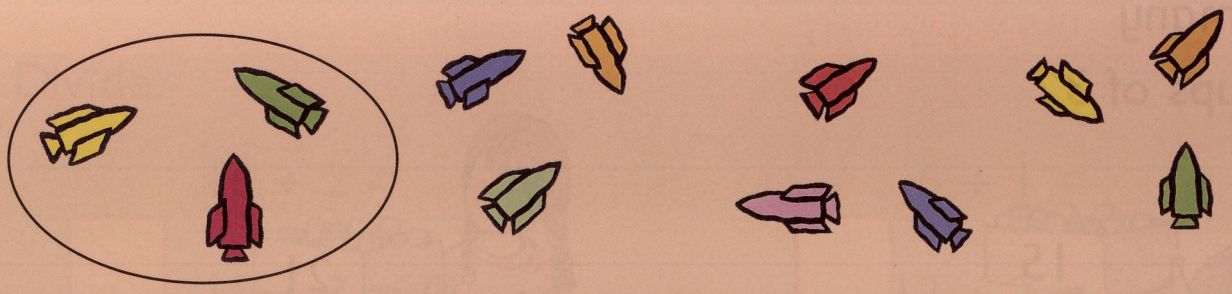

12 How many groups of 3? ___

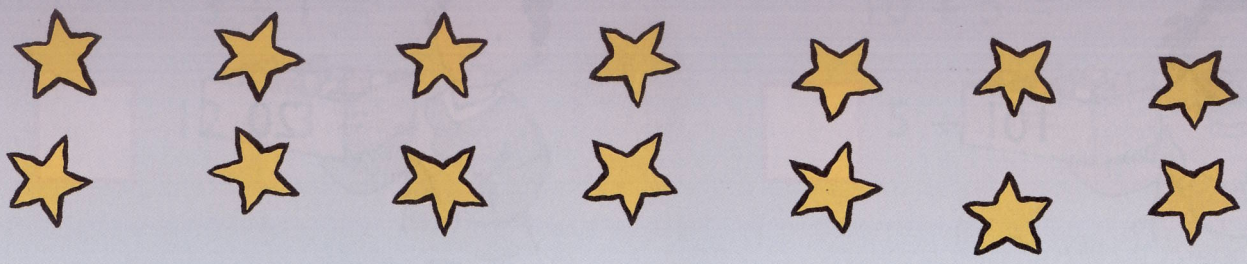

How many groups of 2? ___

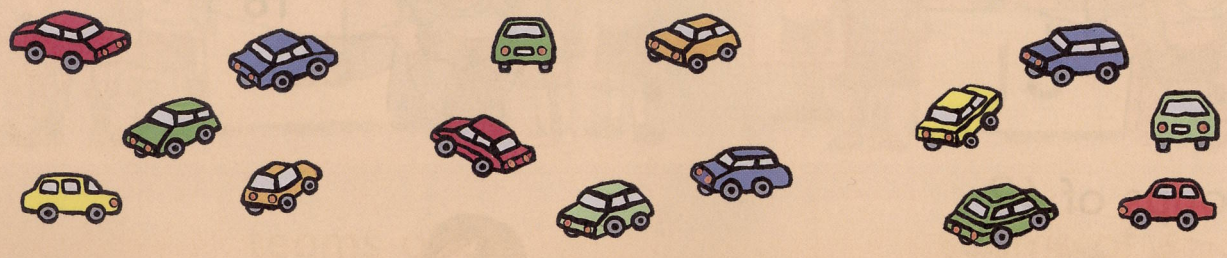

How many groups of 5? ___

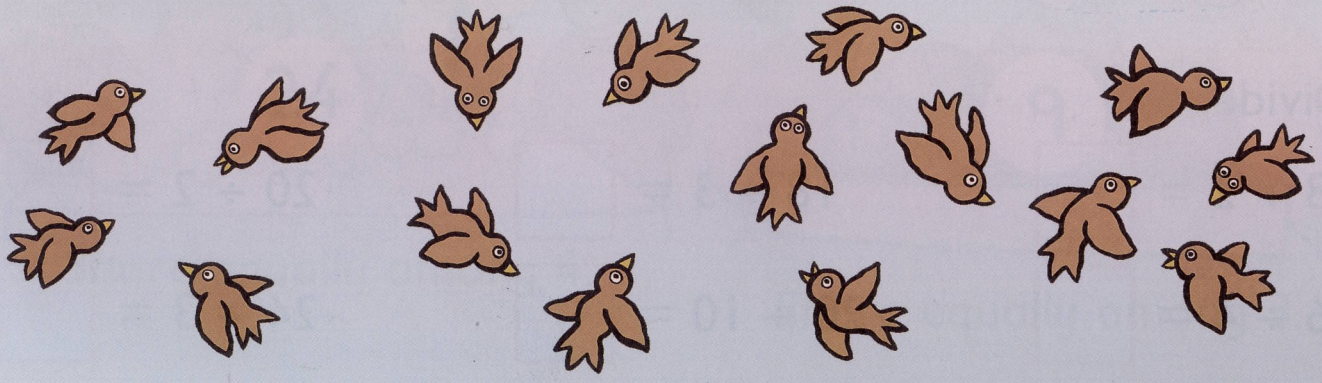

How many groups of 4? ___